UNIVERSITY OF CAMBRIDGE INTERNATIONAL EXAMINATIONS
General Certificate of Education Advanced Subsidiary Level and Advanced Level

GEOGRAPHY **9696/23**

Paper 2 Advanced Physical Options **October/November 2013**

INSERT

1 hour 30 minutes

READ THESE INSTRUCTIONS FIRST

This Insert contains all the Figures and the Photographs referred to in the questions.

This document consists of **4** printed pages.

DC (SJF/SW) 64361/4
© UCLES 2013

UNIVERSITY of CAMBRIDGE
International Examinations

https://xtremepape.rs/

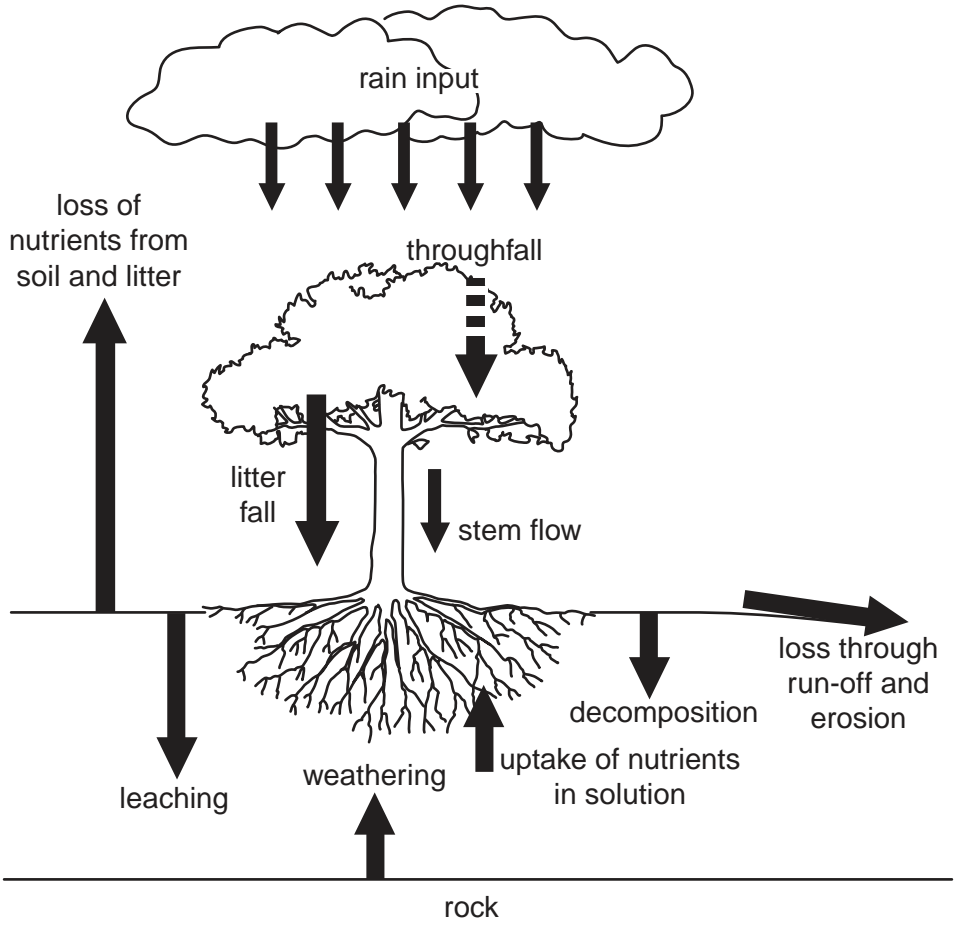

Fig. 1 for Question 1

Nutrient cycling in tropical rainforests

https://xtremepape.rs/

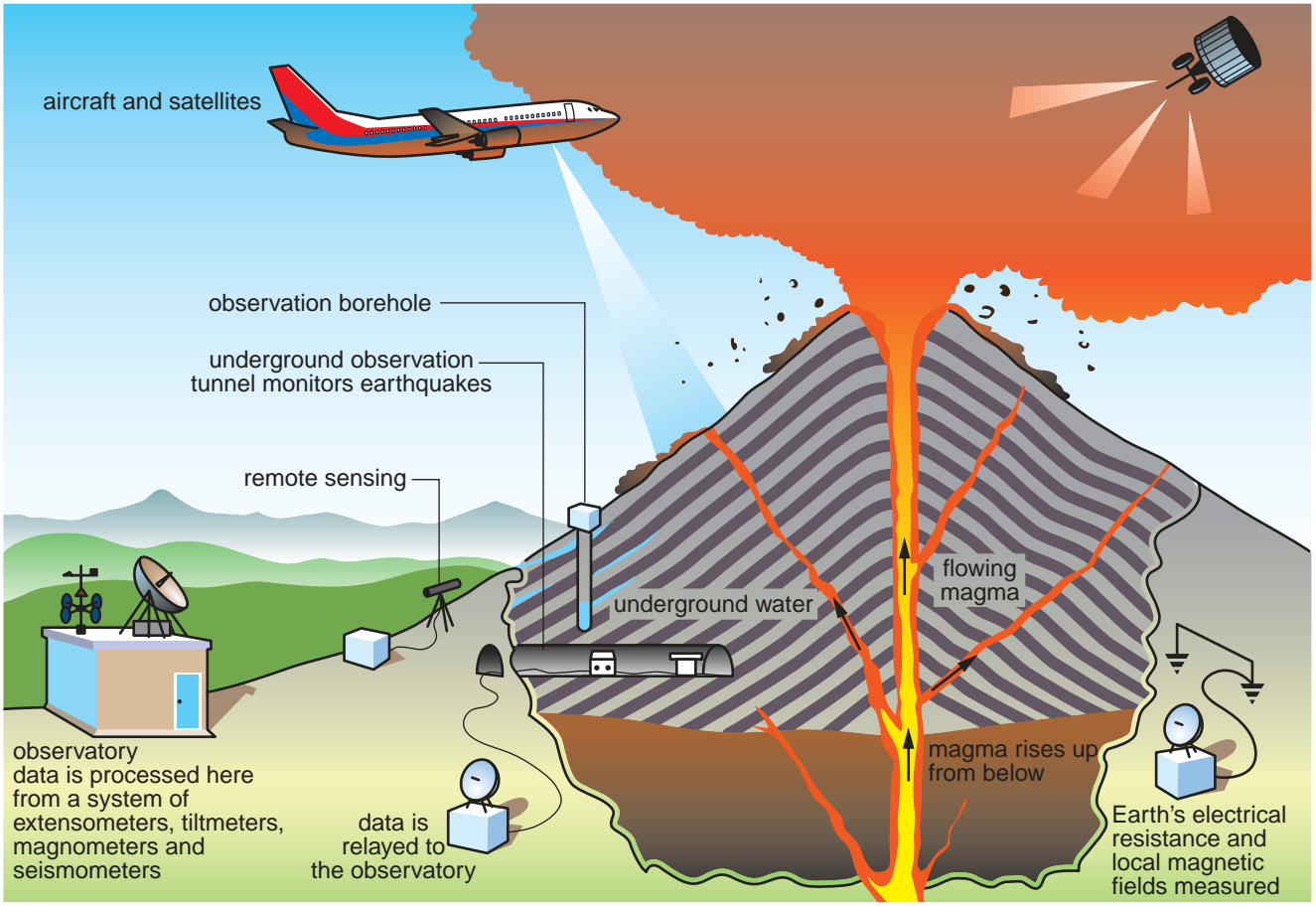

Fig. 2 for Question 5

Some methods of prediction of volcanic eruptions

https://xtremepape.rs/

Photograph A for Question 3

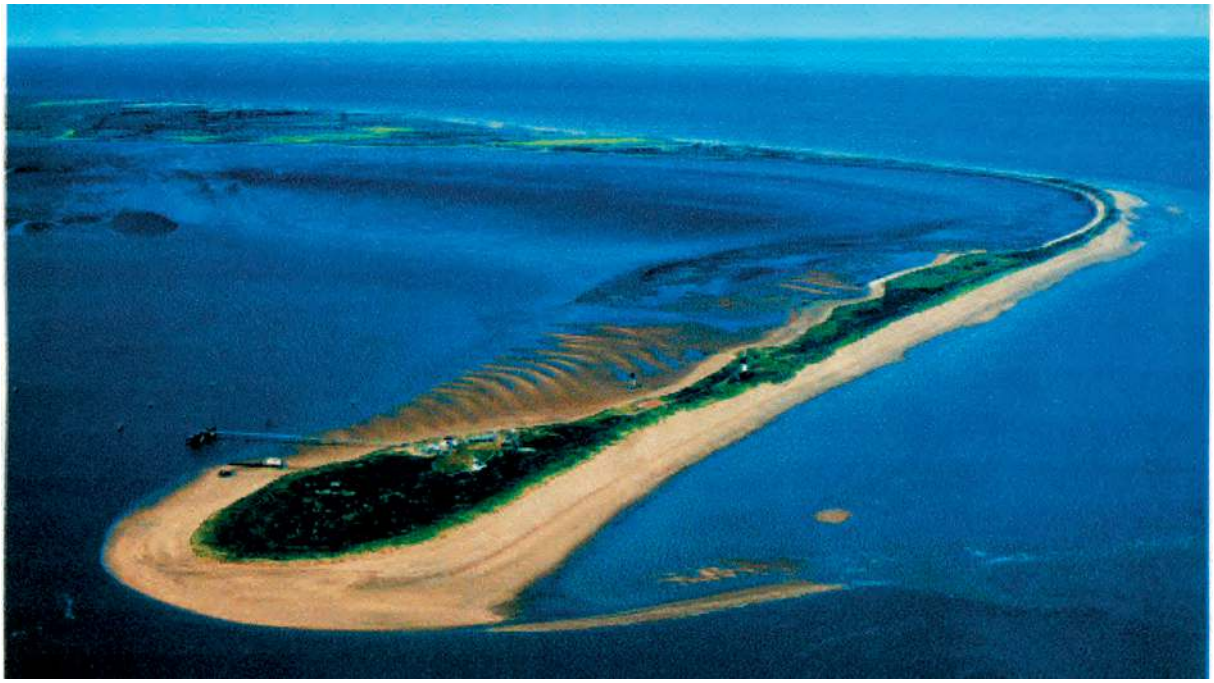

Some coastal landforms

Photograph B for Question 7

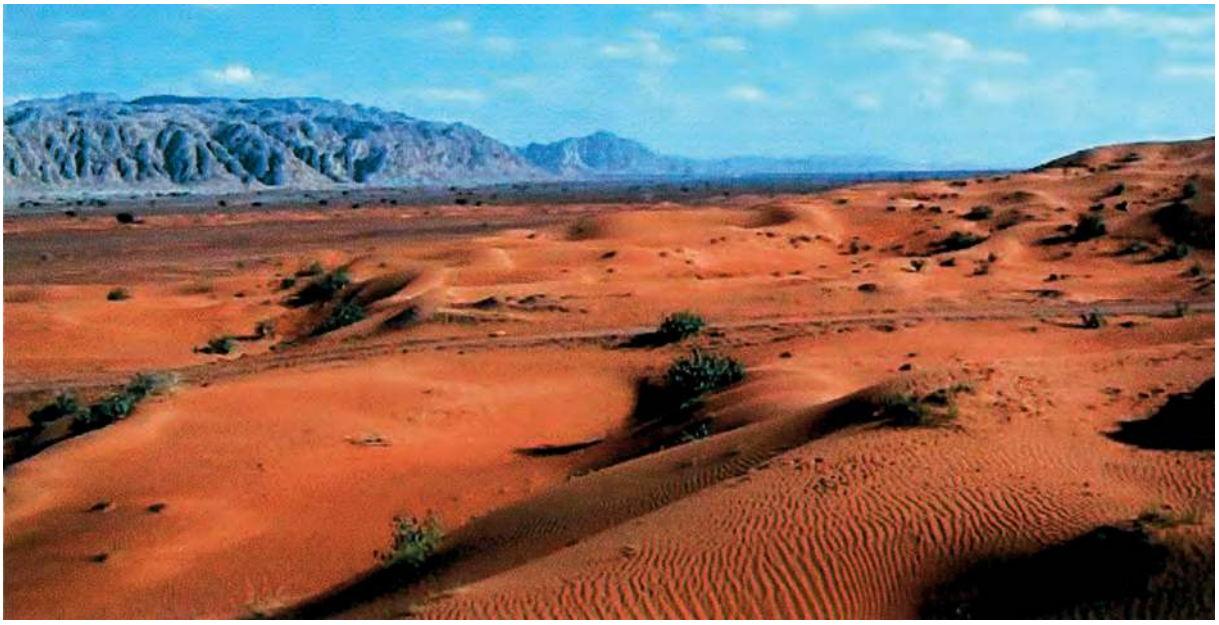

Some landforms in a hot arid area

Permission to reproduce items where third-party owned material protected by copyright is included has been sought and cleared where possible. Every reasonable effort has been made by the publisher (UCLES) to trace copyright holders, but if any items requiring clearance have unwittingly been included, the publisher will be pleased to make amends at the earliest possible opportunity.

University of Cambridge International Examinations is part of the Cambridge Assessment Group. Cambridge Assessment is the brand name of University of Cambridge Local Examinations Syndicate (UCLES), which is itself a department of the University of Cambridge.

© UCLES 2013

https://xtremepape.rs/